Compare groups of objects

1 Annie and Tommy have these sweets.

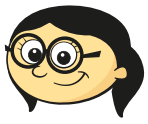

Annie

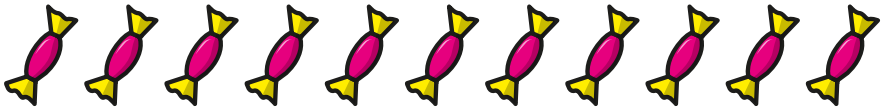

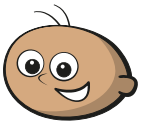

Tommy

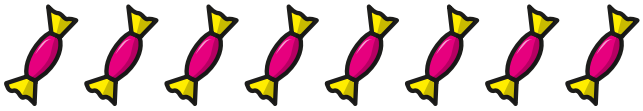

a) Who has the least sweets? Tommy

Complete the sentence.

8 is less than 11

b) Who has the most sweets? Annie

Complete the sentence.

11 is more than 8

2 Teddy and Amir have these cookies.

Teddy 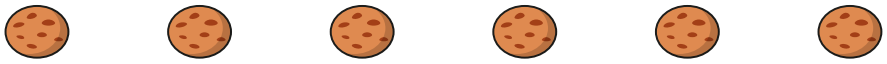

Amir 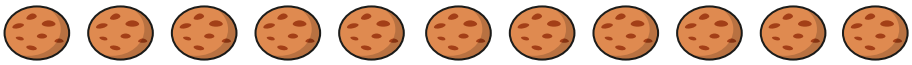

Who has the most cookies? Amir

How do you know?

Complete the sentence.

11	is more than	6

3 Write greater or less to complete the statements.

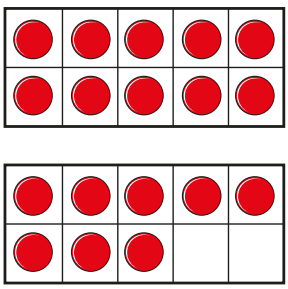

is less than

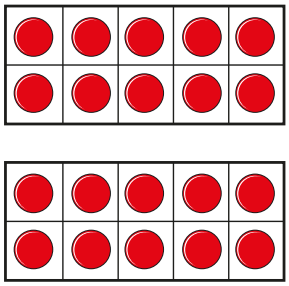

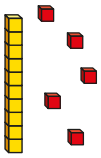

is greater than

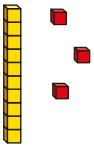

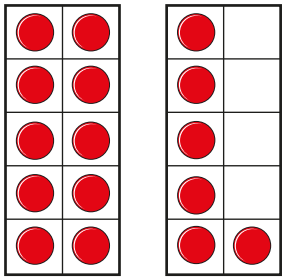

is less than

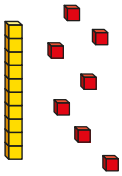

4 Draw counters to make the statement true.

Various answers for each.

a)

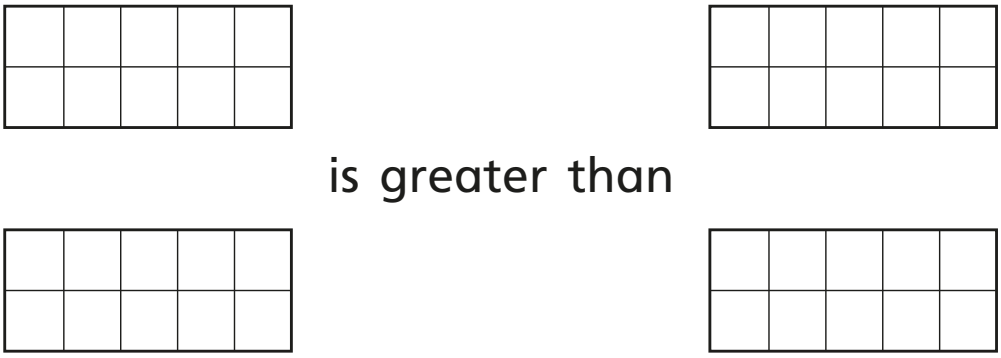

is greater than

b)

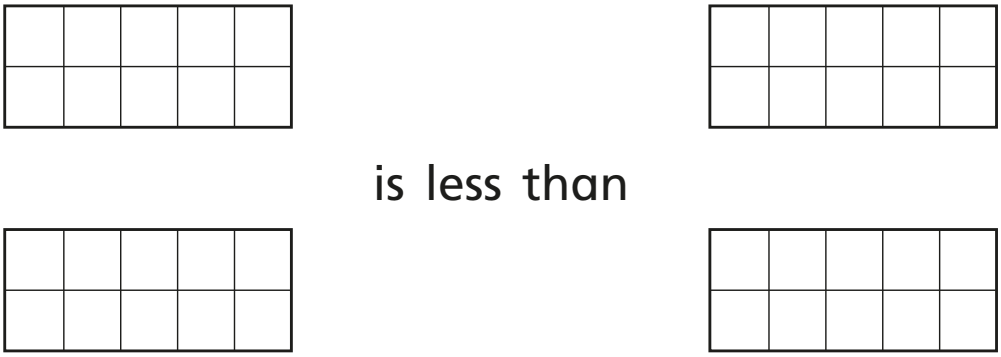

is less than

c)

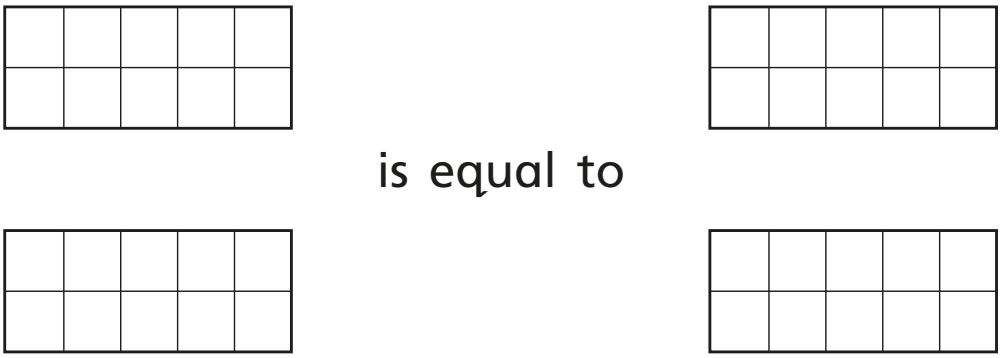

is equal to

Is there more than one answer for each?

© White Rose Maths 2019