Numbers from 11 to 20

1 Complete the table.

Picture	Numeral	Word
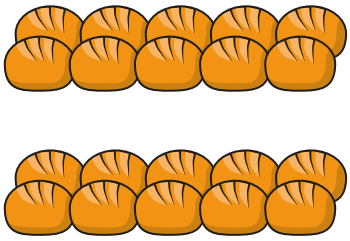	20	
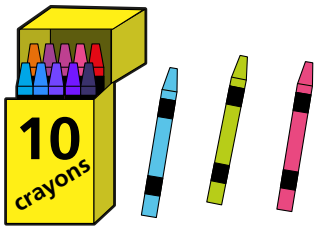		
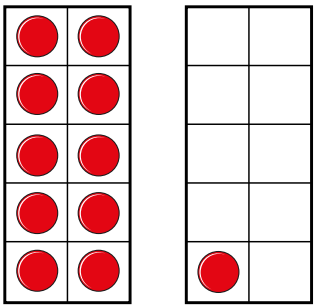		
	12	
		seventeen

2 Draw counters to show 14 in three different ways.

a)

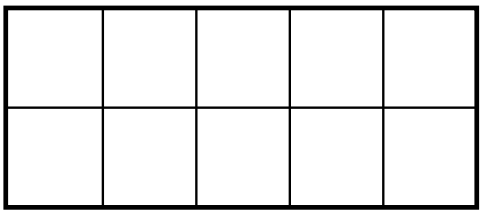

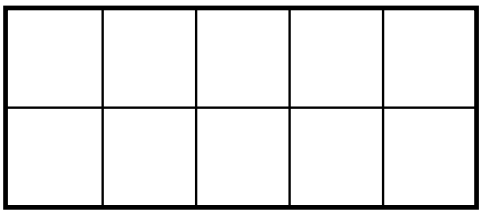

b)

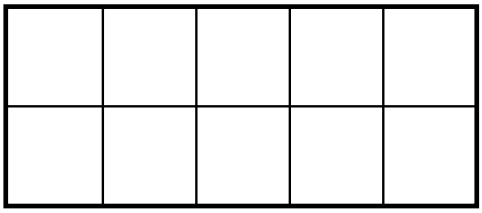

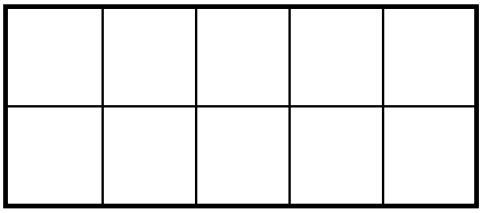

c)

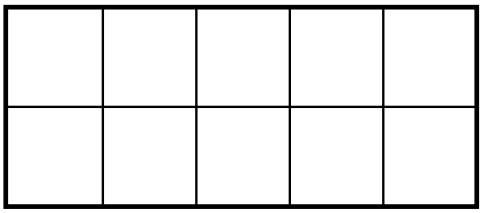

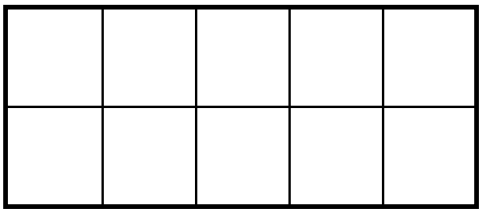

3

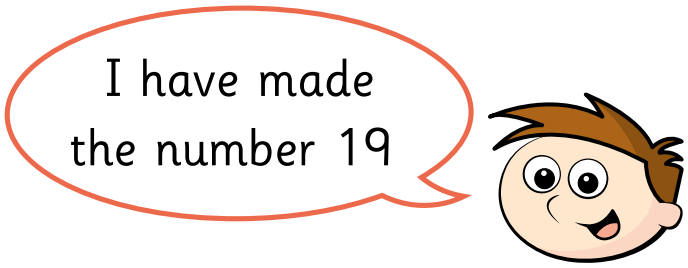

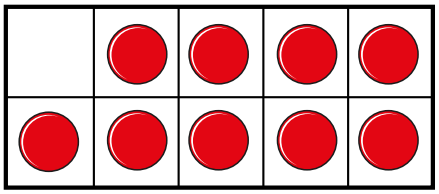

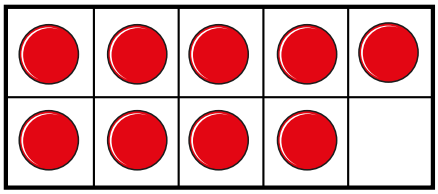

Has Teddy made the number 19?

© White Rose Maths 2019