24-hour clock

1 Here are some times.

06:15 13:07 09:29 19:53 21:40

01:36 15:19 04:42 08:00 20:00

a) Write the times into the correct part of the table.

am	pm

How did you know which time went where?
Talk to a partner.

b) Kim gets up at 8:00 am.

Which of the times from the table is this? _____

c) Scott goes to bed at 8:00 pm.

Which of the times from the table is this? _____

2 Match the times.

6:15 am	02:15
6:15 pm	16:15
4:15 pm	18:15
2:15 pm	14:15
2:15 am	06:15

3 Alex is planning her day.

a)

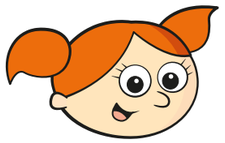

I will go to school at 8 o'clock in the morning.

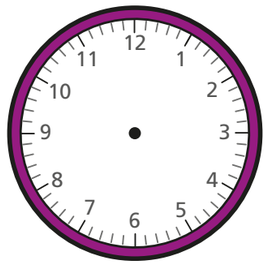

Show this time on each clock.
Use 24-hour time on the digital clock.

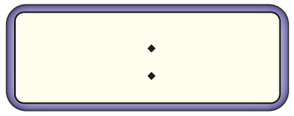

b)

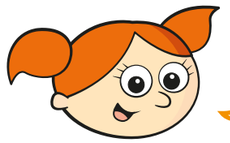

I will go to bed at 8:00 pm.

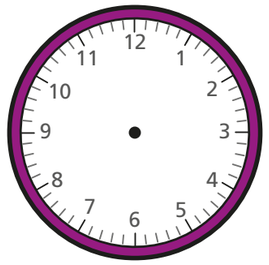

Show this time on each clock.
Use 24-hour time on the digital clock.

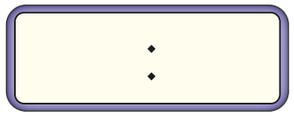

What is the same about your answers to parts a) and b)?
What is different?

© White Rose Maths 2020

4 Complete the sentences.

a) 07:45 is quarter to 8 in the _____.

b) 13:40 is twenty to 2 in the _____.

c) _____ is twenty-five past 8 in the morning.

d) _____ is quarter past 7 in the evening.

e) 15:45 is quarter to [ ] in the _____.

5 Rosie, Ron, Annie and Mo are telling the time.

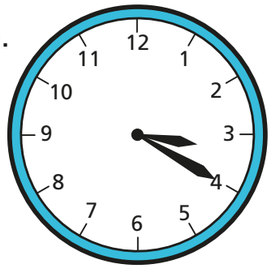

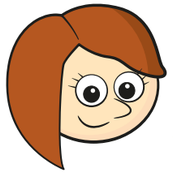

It is 03:20

Rosie

It is 15:20

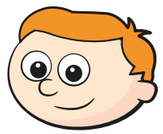

Ron

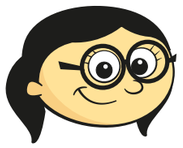

It is 3:20 am.

Annie

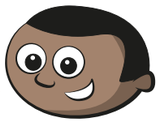

It is 3:20 pm.

Mo

Who is correct? Circle your answer.

Rosie **Ron** **Annie** **Mo** **can't tell**

Talk about it with a partner.

6 Write the times as 24-hour clock times.

a) 3:27 am	_____	**b)** 3:27 pm	_____
2:27 am	_____	4:27 pm	_____
1:27 am	_____	5:27 pm	_____
12:27 am	_____	6:27 pm	_____

7 Write the 24-hour clock times using am and pm.

a) 04:14	_____	**e)** 13:27	_____
b) 09:41	_____	**f)** 19:17	_____
c) 12:56	_____	**g)** 20:48	_____
d) 00:56	_____	**h)** 23:09	_____

8

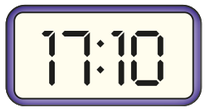

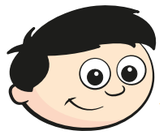

Dexter wants to watch a programme at 6:00 pm.

He looks at his clock and it shows this time.

Oh no!
It is 10 past 7,
I have missed it.

Is Dexter correct? _____

Talk about it with a partner.

© White Rose Maths 2020